परमाणु ऊर्जा शिक्षण सस्ंथा

Atomic Energy Education Society

Class/Sec: II/____ **Subject: Mathematics** **Date: _____**

Name of the Student: _____ **Roll no.:_____**

Lesson – 3 How much can you carry?

A. Tick (√) the correct answer.

1. Which one is the heaviest?

Cycle ☐ Car ☐

Bike ☐ Train ☐

2. Which one of the following will make the see-saw down?

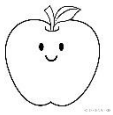

☐

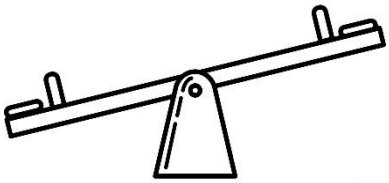

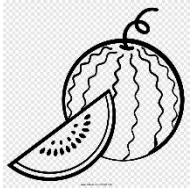

☐

3. Which of the following is heavier?

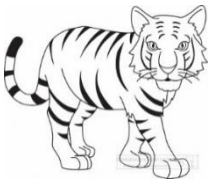

☐

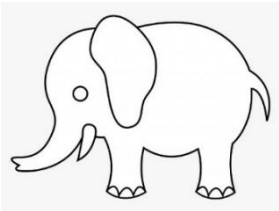

☐

4. Which of the following is lighter?

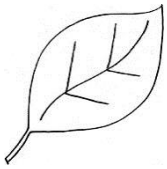

☐

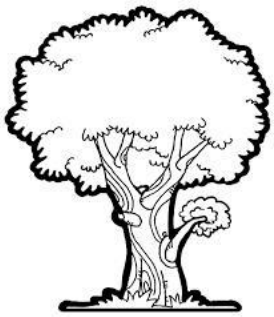

☐

5.

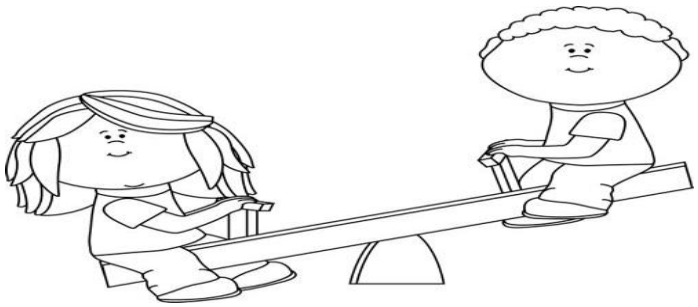

Who is heavier?

Girl ☐ Boy ☐

B. Do as directed.

1)

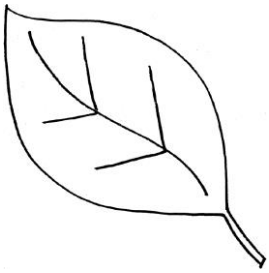

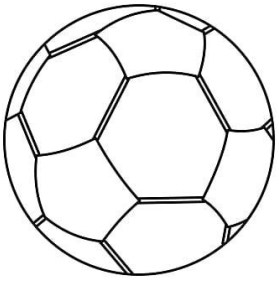

i. Colour the one which is lighter.

ii.

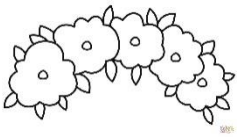

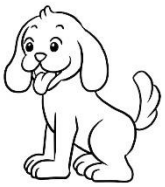

Colour the heavier.

2)

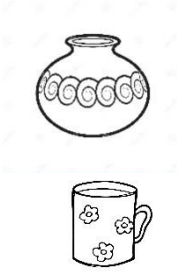

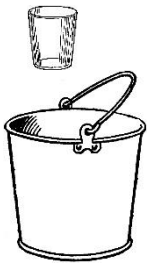

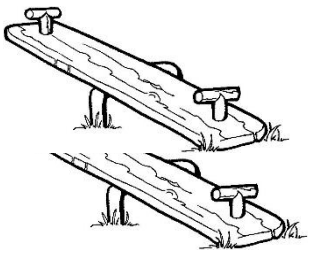

i. Draw a line to match the heavier one.

ii. Draw a line to match the lighter one.

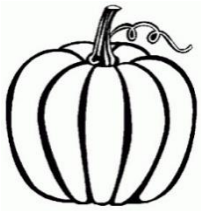
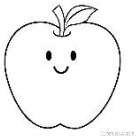
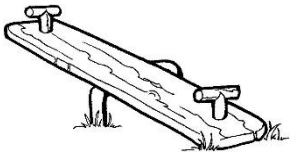
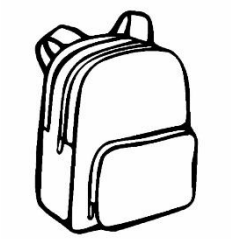
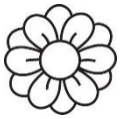
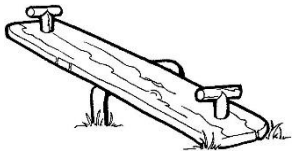

C. Match the picture of the animal with the thing it can carry.

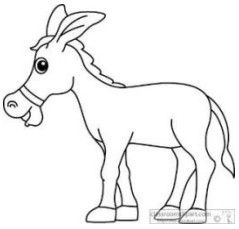
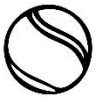
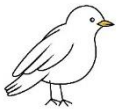
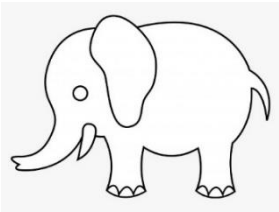
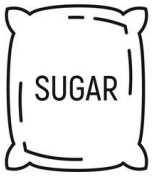

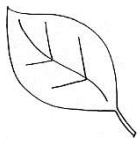
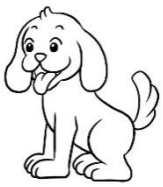
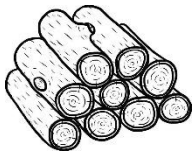