Total no. of printed pages: 6

परमाणु ऊर्जा शिक्षण संस्था

Atomic Energy Education Society

WORKSHEET

CLASS: I **SUB: MATHEMATICS**

Name :_____ Roll No: _____

Q.1) COUNT AND MATCH:-

1) 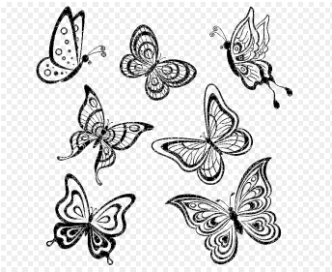 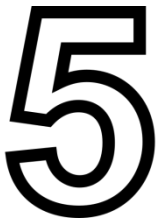

2) 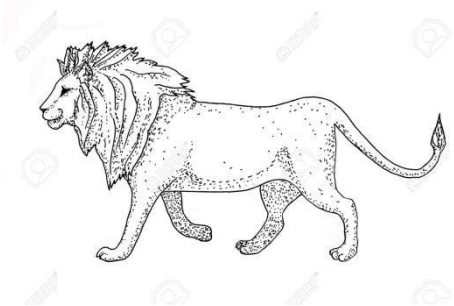 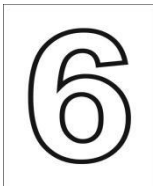

3) 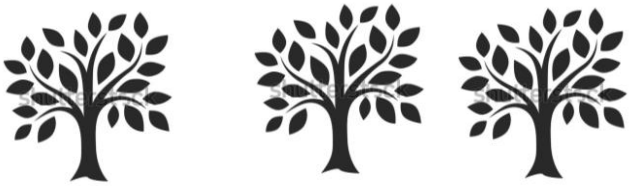 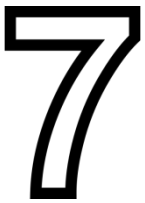

4) 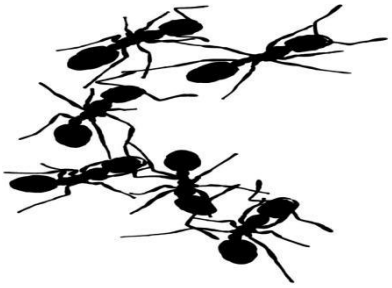 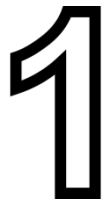

5) 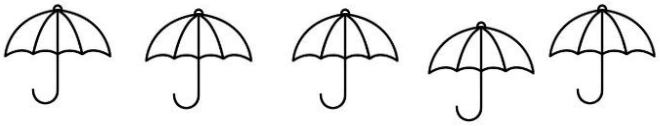 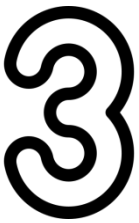

Q.2) Make groups of the following:- :

1)

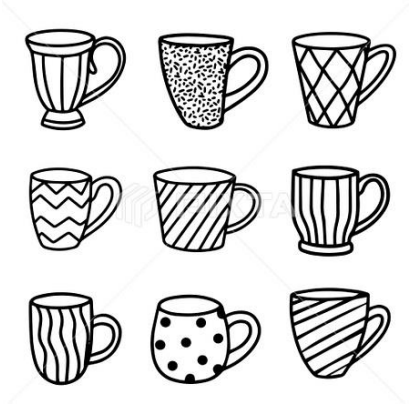

4 cups

2)

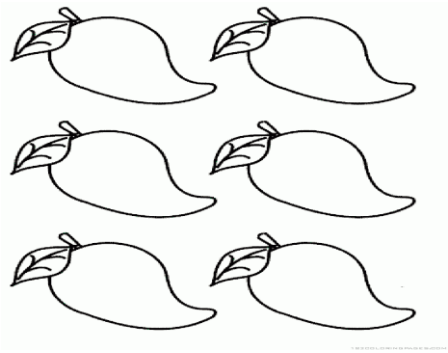

5 mangoes

3)

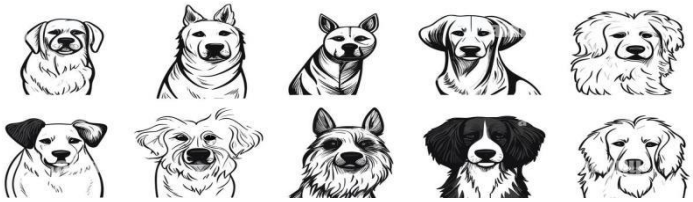

7 dogs

4)

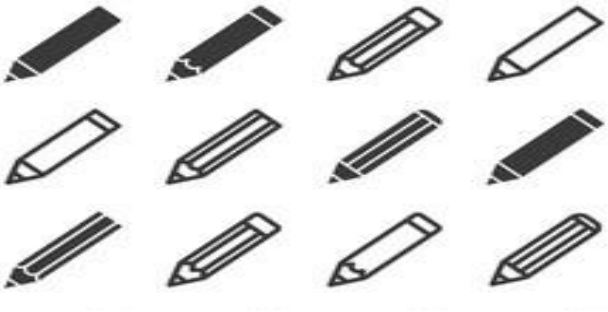

9 pencils

Q.3) Colour the following:- :

a)

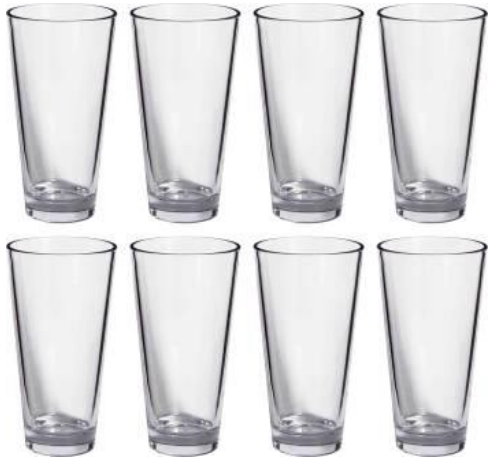

6 Glasses

b)

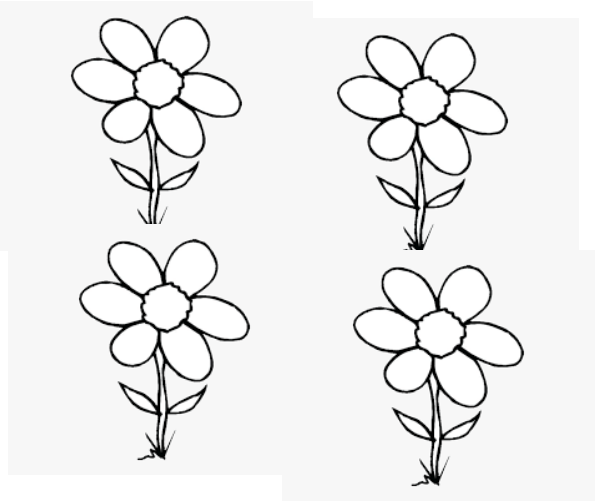

3 Flowers

c)

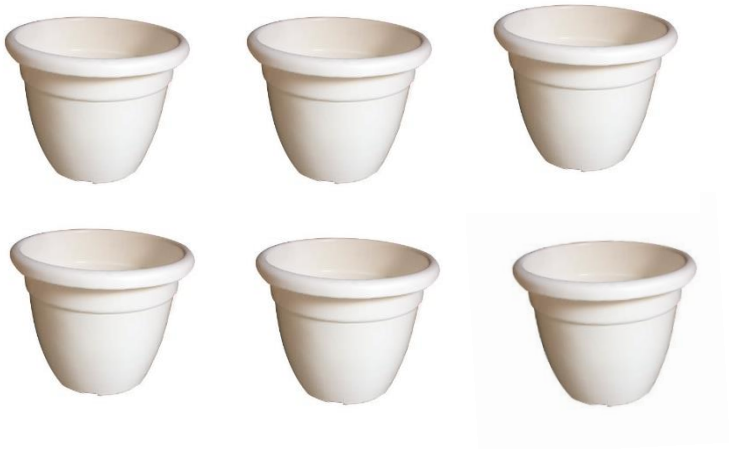

4 pots

d)

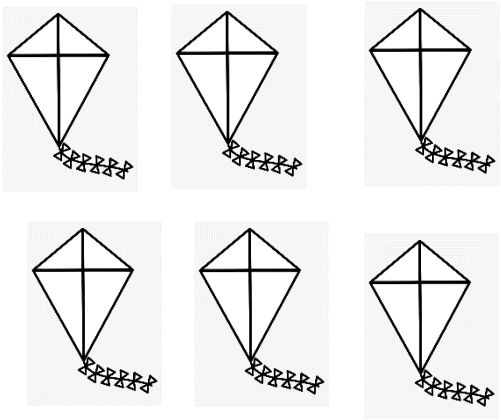

5 kites

e)

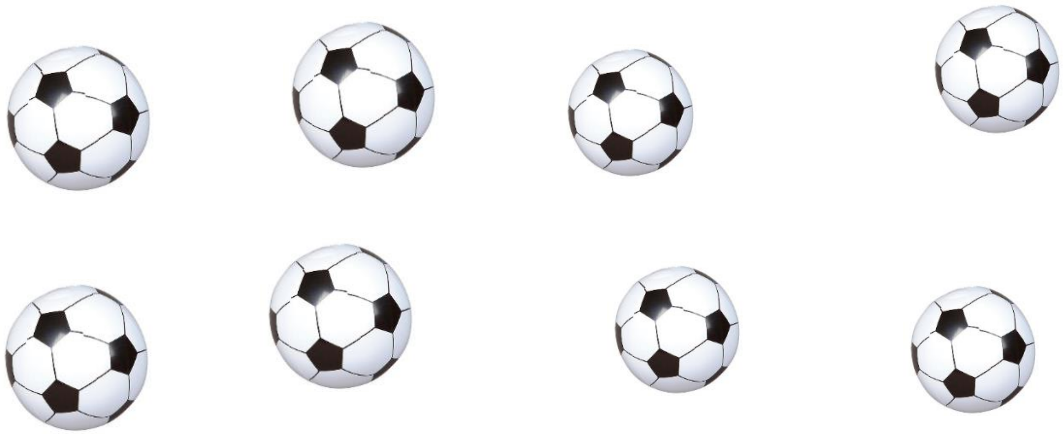

7 Balls

Q.4) Colour the collection which has more objects.

a)

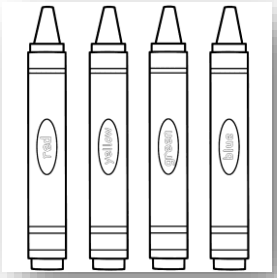

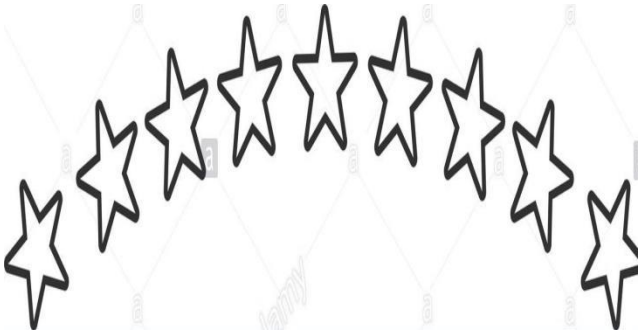

b)

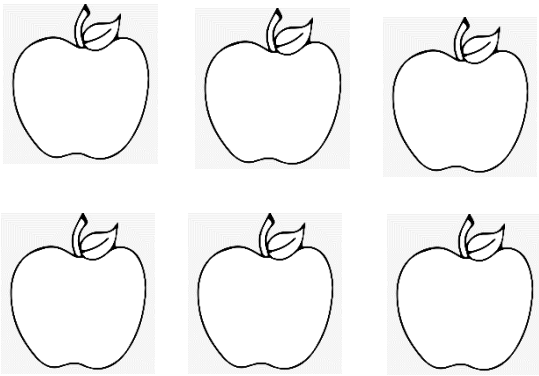

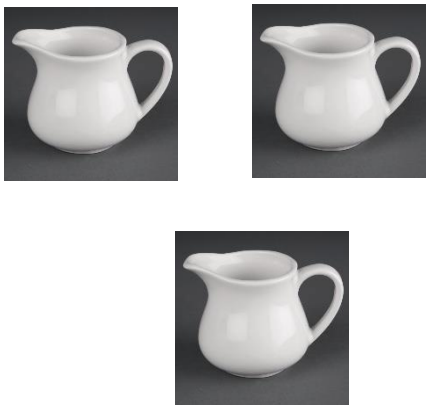

c)

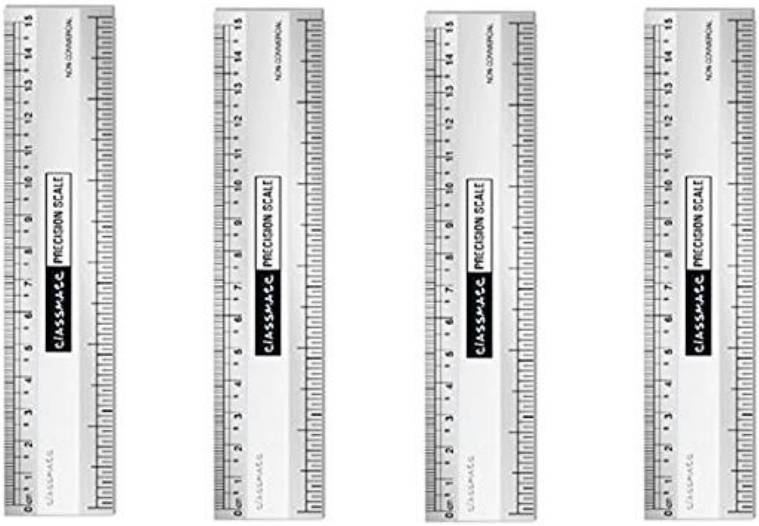

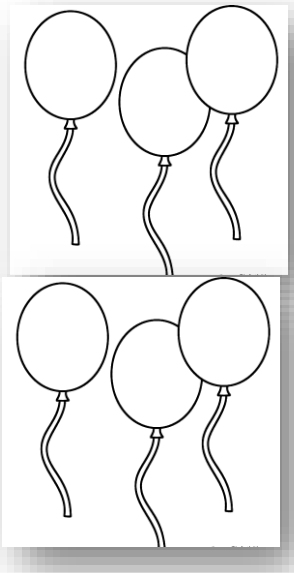

Q.5) Make the collection equal:-

a)

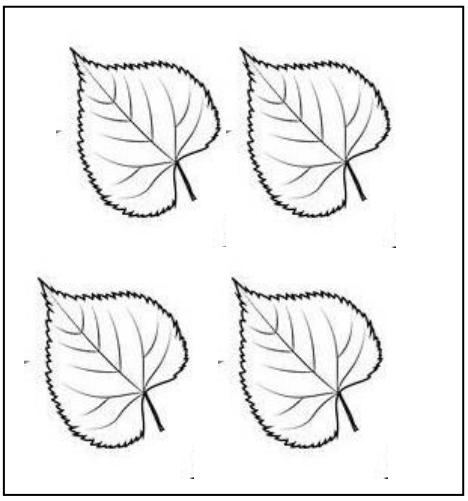

=

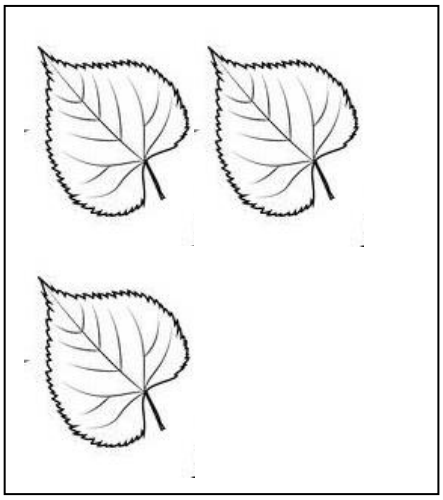

b)

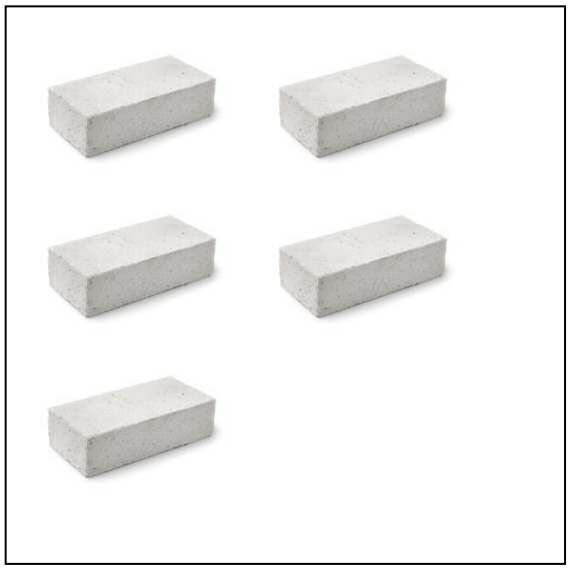

=

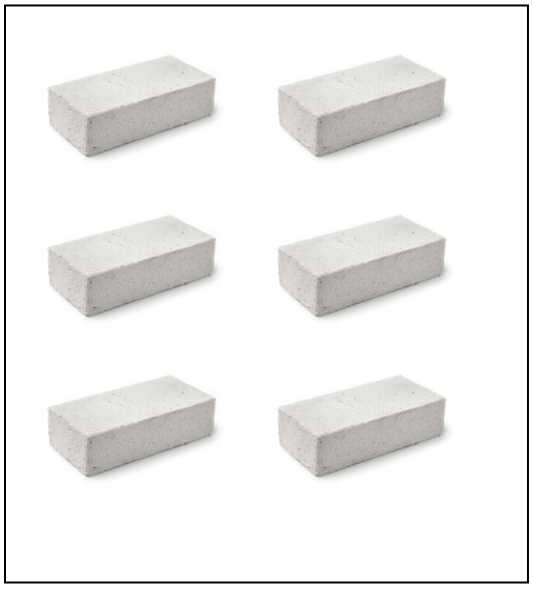

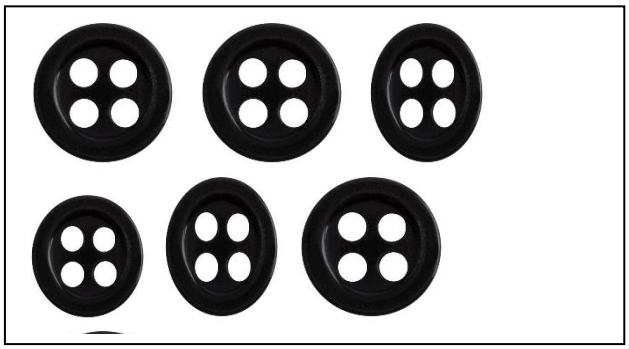

c)

=

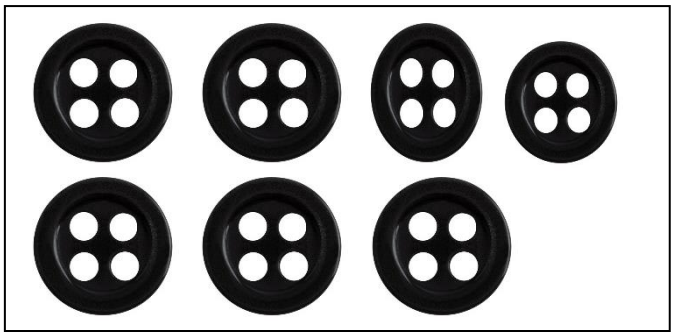

d)

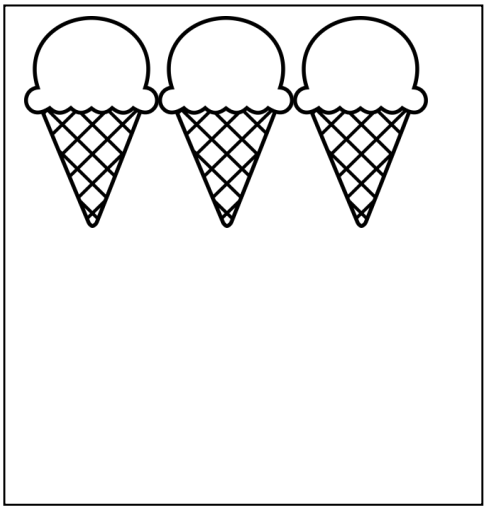

=

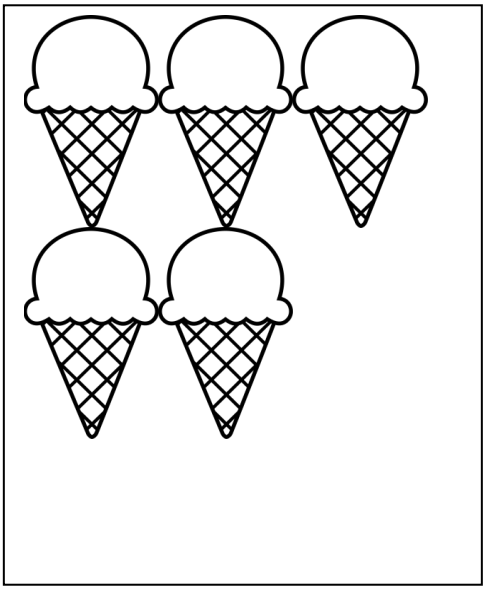

e)

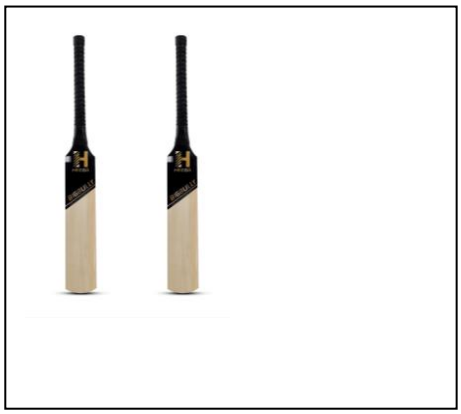

=

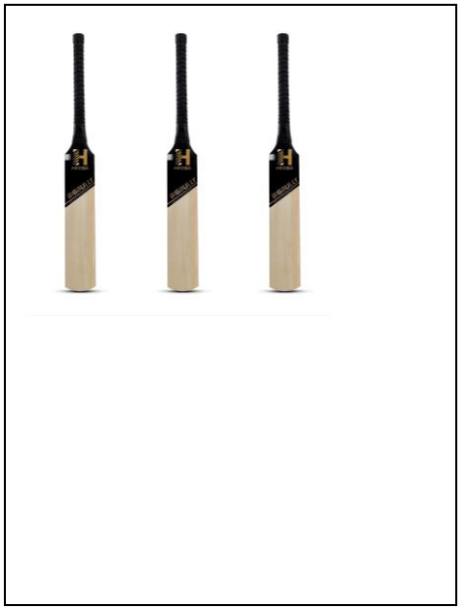

f)

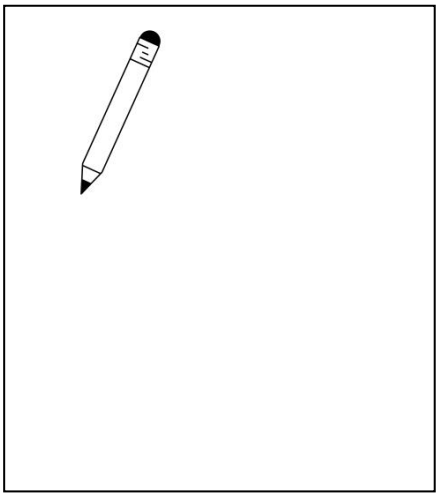

=

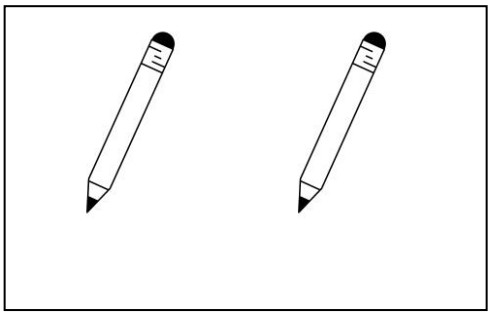